Zap-It 1

Zap-It has a secret process to determine output numbers for input numbers. It selects a different process for each problem. Zap-It works like this:

1. To enter an input number press any 0 to 9 number key.
2. Zap-It displays the corresponding output number on the screen.
3. Zap-It continues to use the same secret process for the entire problem.

Your challenge is to discover the secret process that is used in the three examples. Input numbers are shown inside heavy black circles; output numbers appear on the screen. Use the secret process to show the output numbers for the remaining two examples.

a. Enter the five (input, output) number pairs in the table.
b. Use the number pairs to build a graph.
c. In you own words describe the secret process.
d. Translate your description into algebraic shorthand using x to represent input and f(x) to represent output. The general form is:

$$f(x) = mx + b$$

1.

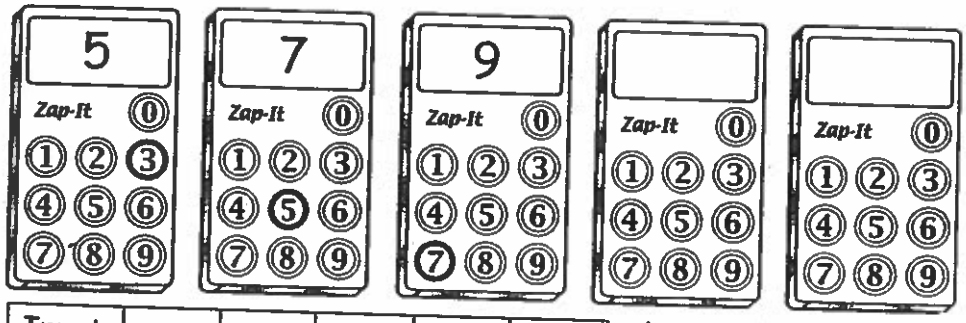

a.

Input					
Output					

b.

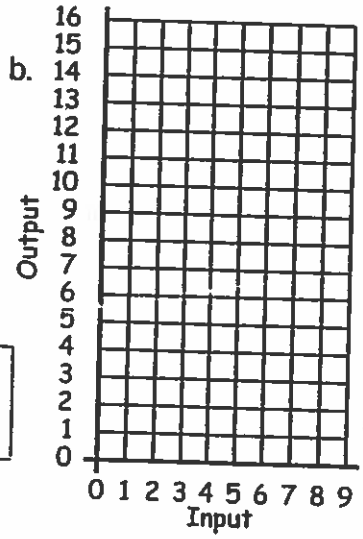

c.

d. Secret Code
f(x) =

2.

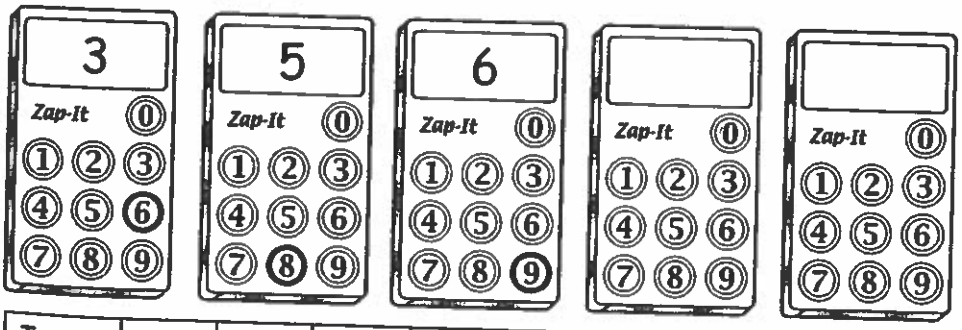

a.

Input					
Output					

b.

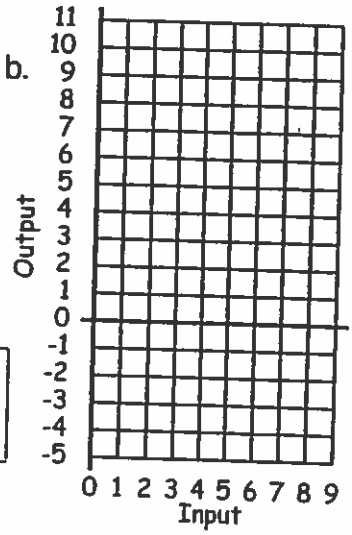

c.

d. Secret Code
f(x) =

© 2005 AIMS Education Foundation

Zap-It 1

3.

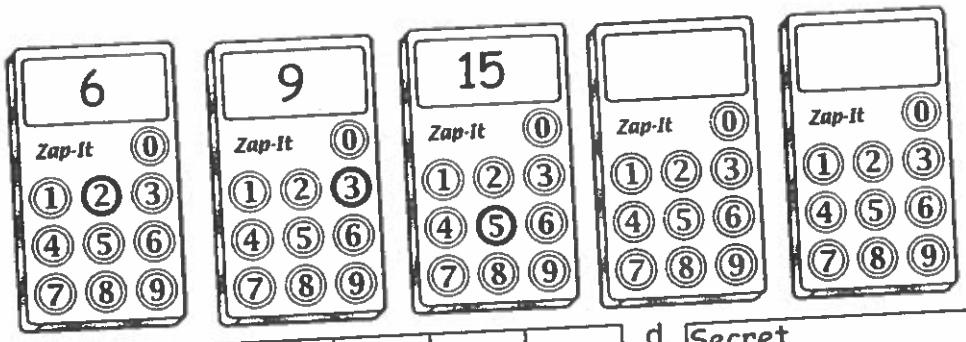

a.

Input					
Output					

b.

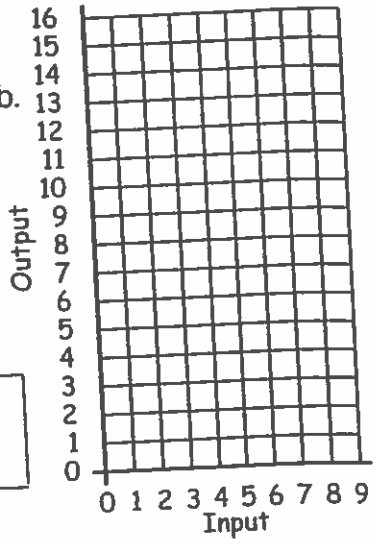

c.

d. Secret Code f(x) =

4.

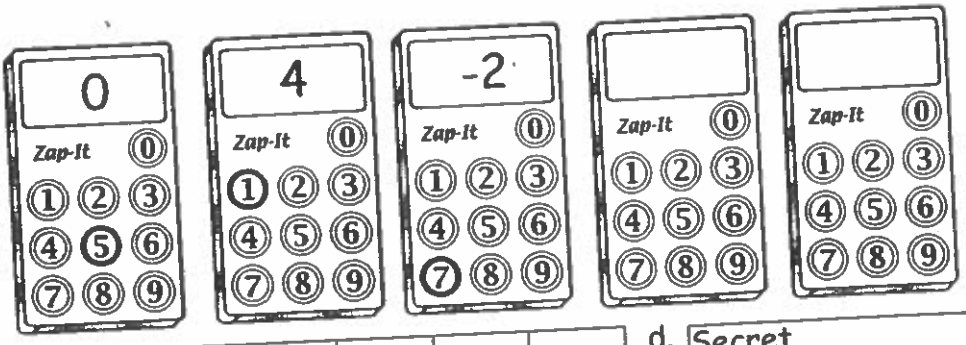

a.

Input					
Output					

b.

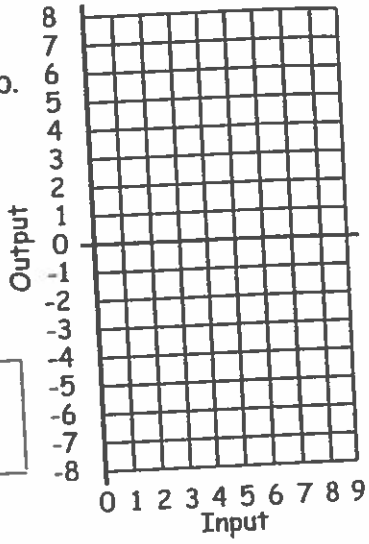

c.

d. Secret Code f(x) =

5.

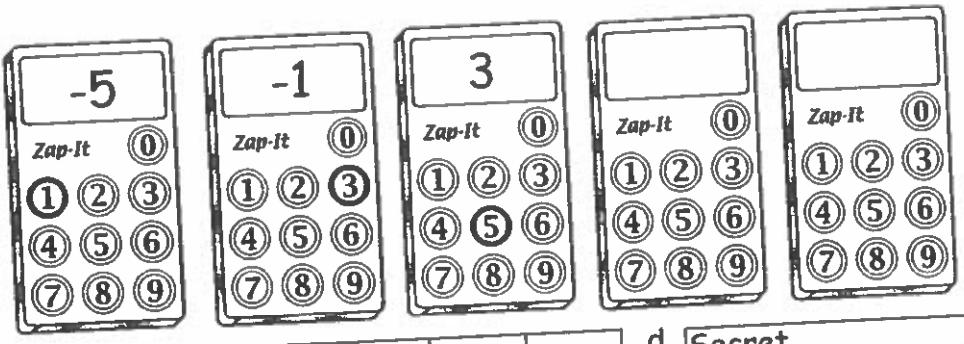

a.

Input					
Output					

b.

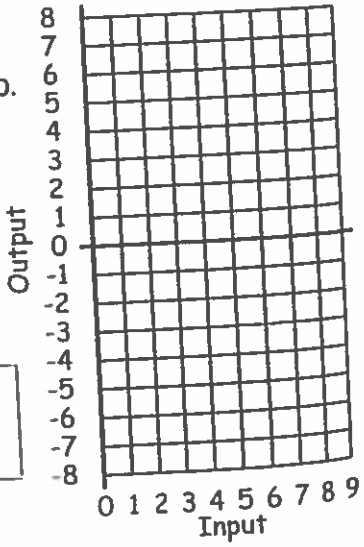

c.

d. Secret Code f(x) =

© 2005 AIMS Education Foundation

Zap-It 1

6.

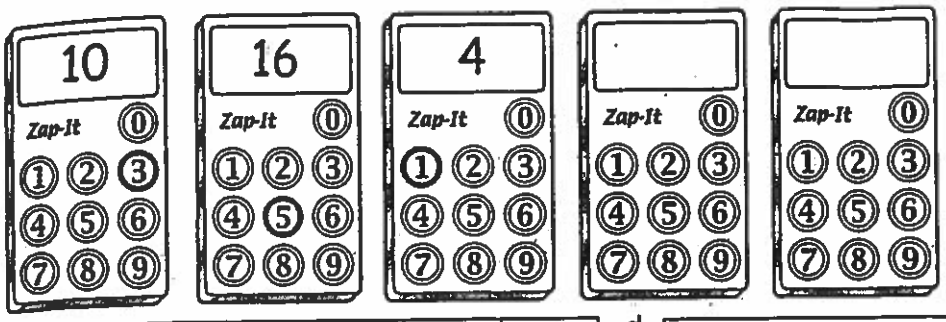

a.

Input					
Output					

b.

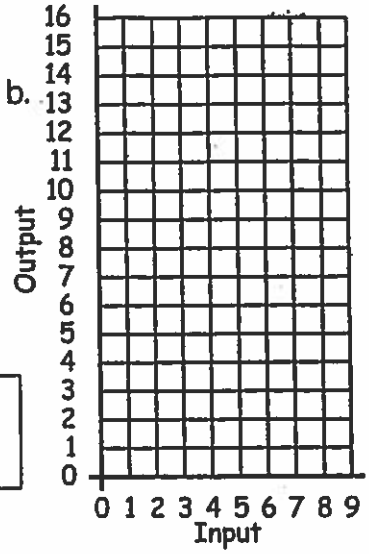

c.

d. Secret Code f(x) =

7.

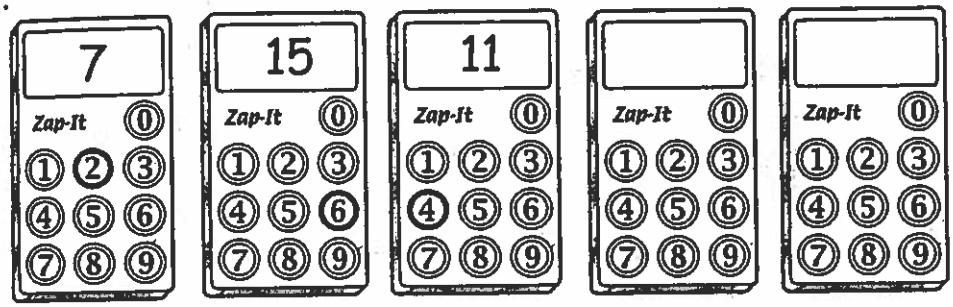

a.

Input					
Output					

b.

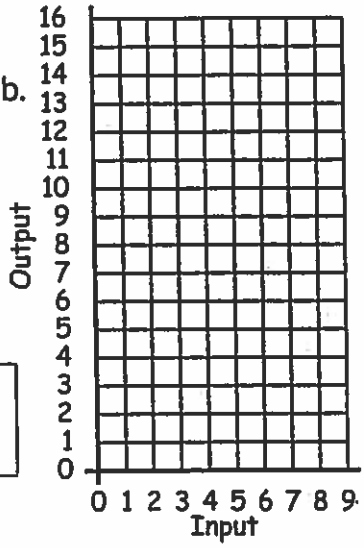

c.

d. Secret Code f(x) =

8.

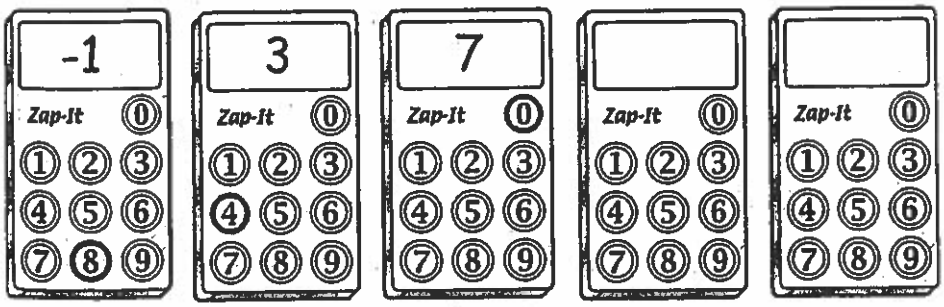

a.

Input					
Output					

b.

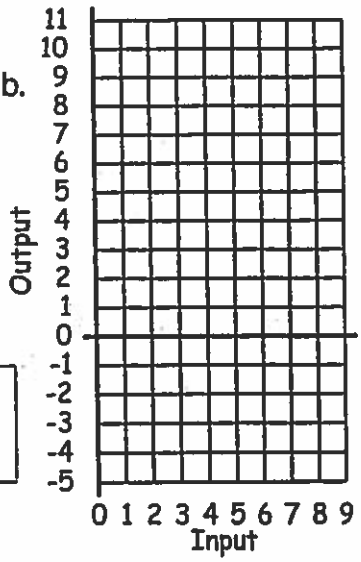

c.

d. Secret Code f(x) =

© 2005 AIMS Education Foundation